Compare numbers

1 Draw counters to represent the sentences.

a)

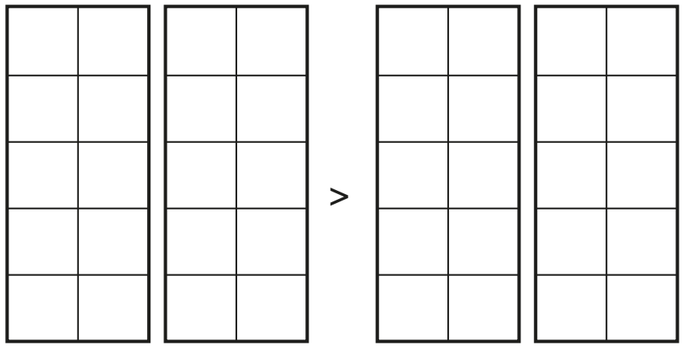

15 is greater than 14

b)

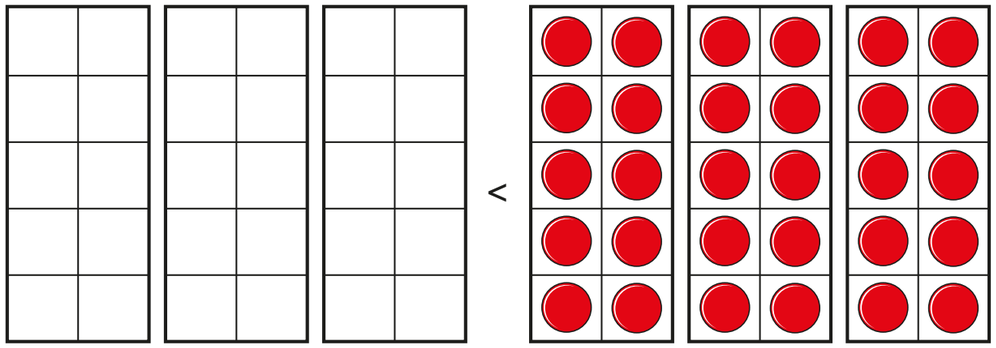

21 is less than 30

2 Write the missing phrase.

greater than | less than | equal to

a) 31 is _____ 34

b) 18 is _____ 8

c) seventy is _____ seventeen

d) 40 + 5 is _____ 45

e) 9 tens is _____ 9 ones

f) 23 ones is _____ 30 + 7

3 Write >, < or = to compare the numbers.

a) 47 ◯ 74

b) 19 ◯ 90

c) 15 ones ◯ 2 tens

d) 71 ◯ 70

e) 8 tens ◯ 9 ones

f) 30 ones ◯ 3 tens

© White Rose Maths 2019

4 Complete the sentences.

a) Forty-eight is greater than _____.

b) ☐ < 15

c) 6 tens = ☐

d) 30 + 9 < ☐

e) ☐ > 11

Is there more than one answer for each?

Talk about it with a partner.

5 Write >, < or = to compare the numbers.

a) 50 ◯ 50 + 7

b) 10 + 20 ◯ 10 + 16

c) 50 ◯ 40 + 17

d) 30 ones ◯ 10 + 19

6

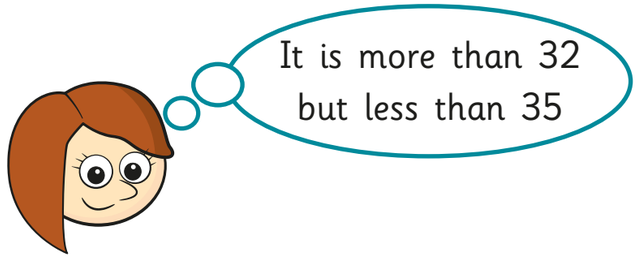

Rosie is thinking of a number.

What number could Rosie be thinking of?

_____

_____

7 Complete the number sentence.

21 < ☐ < 30

Are there any other answers?

How do you know you have found them all?

8 Is this true or false?

2 tens and 13 ones is less than 3 tens.

Use base 10 to represent your answer.

© White Rose Maths 2019